Republic of the Philippines

CAVITE STATE UNIVERSITY

at Engineering Science Building (By Administration)

vite State University (CvSU) invites interested firms/supplier to submit quotation for

wing Room at Engineering Science Building (By Admin - Pakyawan Lahor Gusot)"

1. The C

Dra

E-mail : procurementoffice@cvsu.edu.ph/ rfomain@cvsu.edu.ph

Republic of the Philippines

V	MISCELLANEOUS WORKS (Pesos				

Write grand total in words

[illegible]

[illegible]

[illegible]

e. Provide Wire Clip, Teck screw, blind rivets and mesh tape for installation of Ceiling.

f. Provide decorative wooden molding to [illegible]

[illegible]

1. Installation of Water Pump

Provide [illegible]

[illegible]

ns/consult the end-user a[illegible] project inspector for [illegible] of work. The silence [illegible] See pla[illegible]

[illegible] plans, special provi[illegible] [illegible] emp[illegible]

[illegible] used to mesh [illegible] of

oyed.

V01-2015 [illegible]